Visual Division Name:

**Use the shapes provided to answer the questions.**

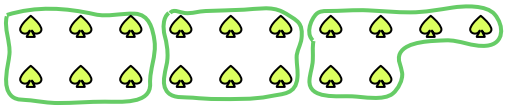

**Ex)** How many groups of 6 can you make with the 18 shapes below?

**1)**

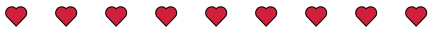

How many groups of 3 can you make with the 9 shapes below?

**2)**

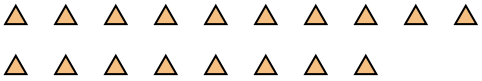

How many groups of 6 can you make with the 18 shapes below?

**3)**

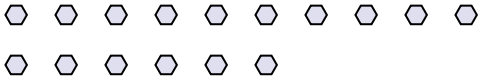

How many groups of 8 can you make with the 16 shapes below?

**4)**

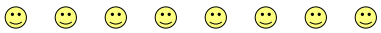

How many groups of 4 can you make with the 8 shapes below?

**5)**

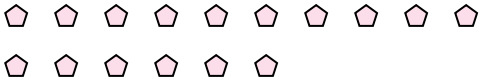

How many groups of 8 can you make with the 16 shapes below?

**6)**

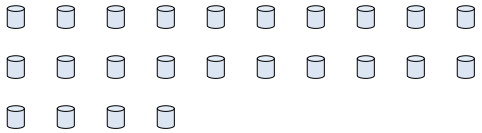

How many groups of 2 can you make with the 24 shapes below?

**7)**

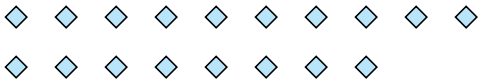

How many groups of 2 can you make with the 18 shapes below?

**8)**

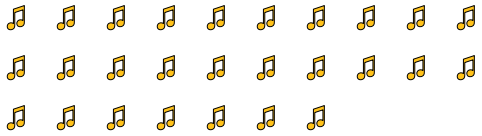

How many groups of 9 can you make with the 27 shapes below?

**9)**

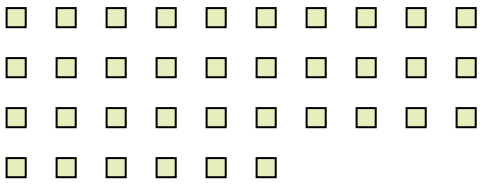

How many groups of 9 can you make with the 36 shapes below?

**10)**

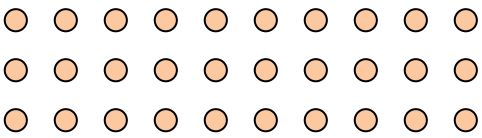

How many groups of 6 can you make with the 30 shapes below?

**11)**

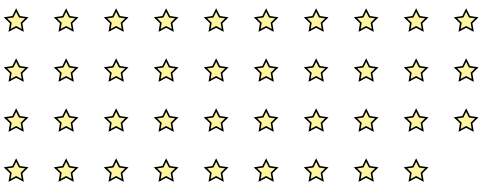

How many groups of 3 can you make with the 39 shapes below?

## Answers

Ex. 3

1. _____
2. _____
3. _____
4. _____
5. _____
6. _____
7. _____
8. _____
9. _____
10. _____
11. _____



| | | | | | | | | | | |
|---|---|---|---|---|---|---|---|---|---|---|
| 1-10 | 91 | 82 | 73 | 64 | 55 | 45 | 36 | 27 | 18 | 9 |
| 11 | 0 | | | | | | | | | |

Visual Division

Name: **Answer Key**

**Use the shapes provided to answer the questions.**

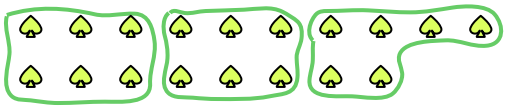

**Ex)** How many groups of 6 can you make with the 18 shapes below?

**1)**

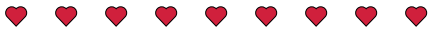

How many groups of 3 can you make with the 9 shapes below?

**2)**

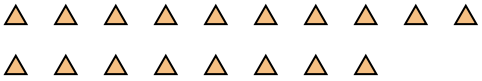

How many groups of 6 can you make with the 18 shapes below?

**3)**

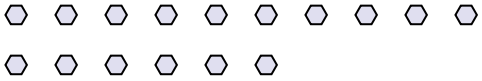

How many groups of 8 can you make with the 16 shapes below?

**4)**

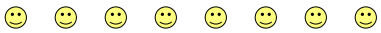

How many groups of 4 can you make with the 8 shapes below?

**5)**

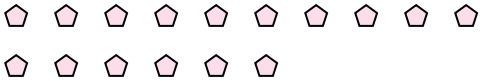

How many groups of 8 can you make with the 16 shapes below?

**6)**

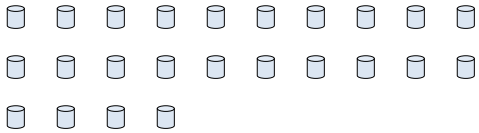

How many groups of 2 can you make with the 24 shapes below?

**7)**

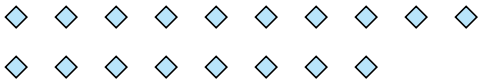

How many groups of 2 can you make with the 18 shapes below?

**8)**

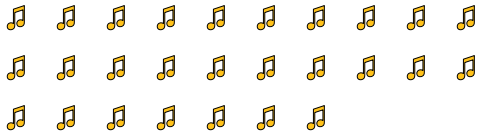

How many groups of 9 can you make with the 27 shapes below?

**9)**

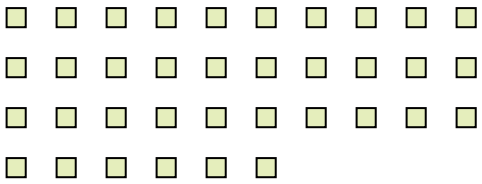

How many groups of 9 can you make with the 36 shapes below?

**10)**

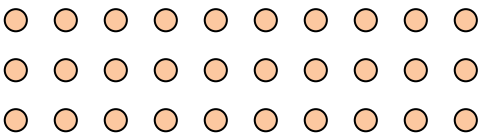

How many groups of 6 can you make with the 30 shapes below?

**11)**

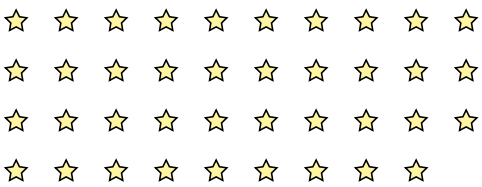

How many groups of 3 can you make with the 39 shapes below?

**Answers**

| | |
|---|---|
| Ex. | 3 |
| 1. | 3 |
| 2. | 3 |
| 3. | 2 |
| 4. | 2 |
| 5. | 2 |
| 6. | 12 |
| 7. | 9 |
| 8. | 3 |
| 9. | 4 |
| 10. | 5 |
| 11. | 13 |



| | | | | | | | | | | |
|---|---|---|---|---|---|---|---|---|---|---|
| 1-10 | 91 | 82 | 73 | 64 | 55 | 45 | 36 | 27 | 18 | 9 |
| 11 | 0 | | | | | | | | | |