Visual Division

Name:

Use the shapes provided to answer the questions.

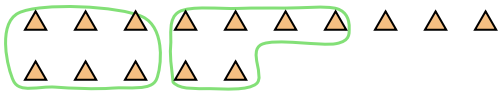

Ex) There are 15 shapes below.How many groups of 6 can you make with them?How many will you have left over?

1)

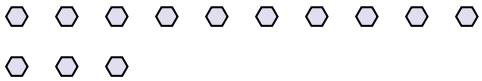

There are 13 shapes below.How many groups of 6 can you make with them?How many will you have left over?

2)

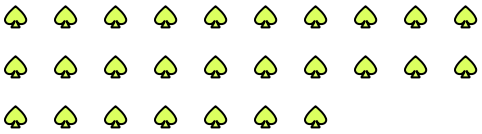

There are 27 shapes below.How many groups of 4 can you make with them?How many will you have left over?

3)

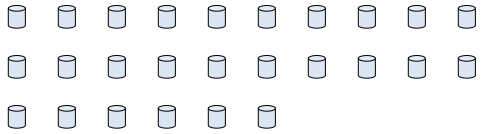

There are 26 shapes below.How many groups of 4 can you make with them?How many will you have left over?

4)

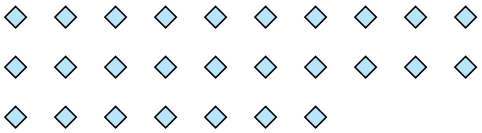

There are 27 shapes below.How many groups of 4 can you make with them?How many will you have left over?

5)

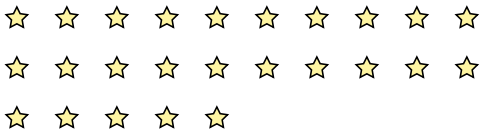

There are 25 shapes below.How many groups of 7 can you make with them?How many will you have left over?

6)

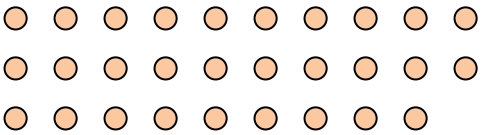

There are 29 shapes below.How many groups of 8 can you make with them?How many will you have left over?

7)

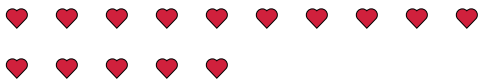

There are 15 shapes below.How many groups of 6 can you make with them?How many will you have left over?

8)

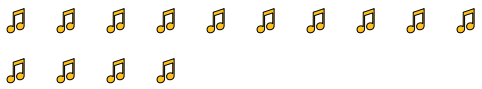

There are 14 shapes below.How many groups of 6 can you make with them?How many will you have left over?

9)

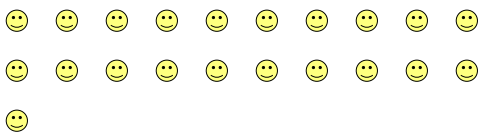

There are 21 shapes below.How many groups of 7 can you make with them?How many will you have left over?

Answers

Ex.	2	3
1.		
2.		
3.		
4.		
5.		
6.		
7.		
8.		
9.		

Visual Division

Name: **Answer Key**

Use the shapes provided to answer the questions.

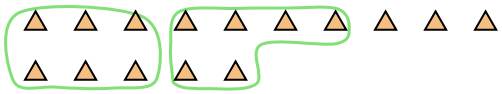

Ex) There are 15 shapes below.How many groups of 6 can you make with them?How many will you have left over?

1)

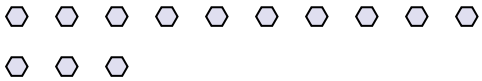

There are 13 shapes below.How many groups of 6 can you make with them?How many will you have left over?

2)

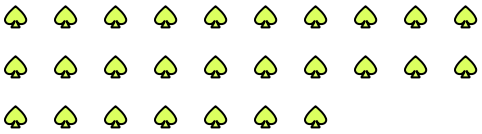

There are 27 shapes below.How many groups of 4 can you make with them?How many will you have left over?

3)

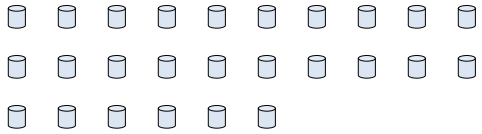

There are 26 shapes below.How many groups of 4 can you make with them?How many will you have left over?

4)

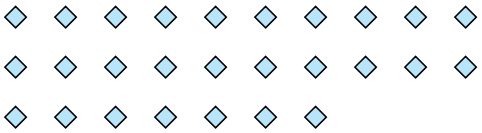

There are 27 shapes below.How many groups of 4 can you make with them?How many will you have left over?

5)

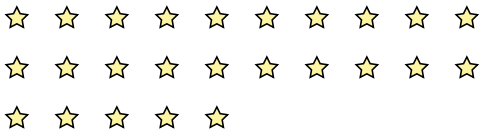

There are 25 shapes below.How many groups of 7 can you make with them?How many will you have left over?

6)

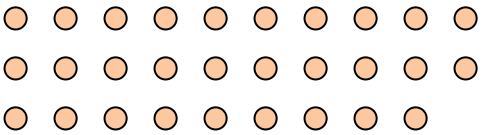

There are 29 shapes below.How many groups of 8 can you make with them?How many will you have left over?

7)

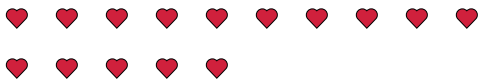

There are 15 shapes below.How many groups of 6 can you make with them?How many will you have left over?

8)

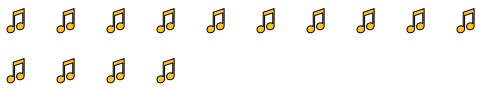

There are 14 shapes below.How many groups of 6 can you make with them?How many will you have left over?

9)

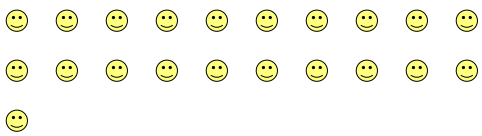

There are 21 shapes below.How many groups of 7 can you make with them?How many will you have left over?

Answers

Ex.	2	3
1.	2	1
2.	6	3
3.	6	2
4.	6	3
5.	3	4
6.	3	5
7.	2	3
8.	2	2
9.	3	0